# Unit 9: Angle and Segment Relationship Extension Problems

1.

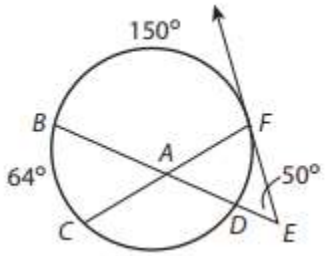

Find the measure of $m\,\widehat{FD}$ and $m\,\widehat{CD}$.

2.

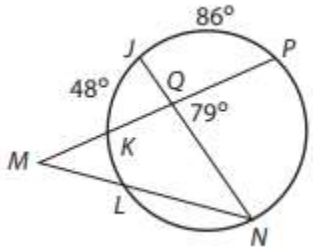

Find the measure of $m\,\widehat{KN}$ and $m\,\widehat{NP}$.

3.

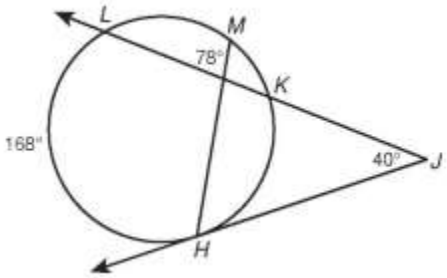

Find the measure of $m\,\widehat{LM}$

4.

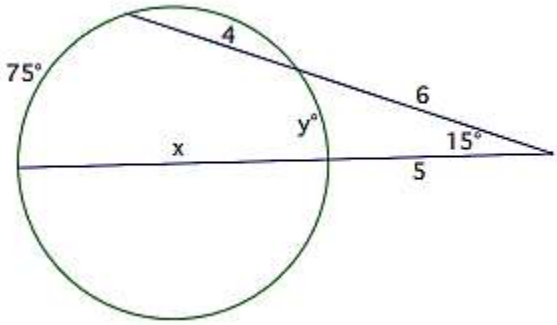

Solve for x and y.